Lecture 12

Examples and Problems:
Law of Atmospheres, Global Warming

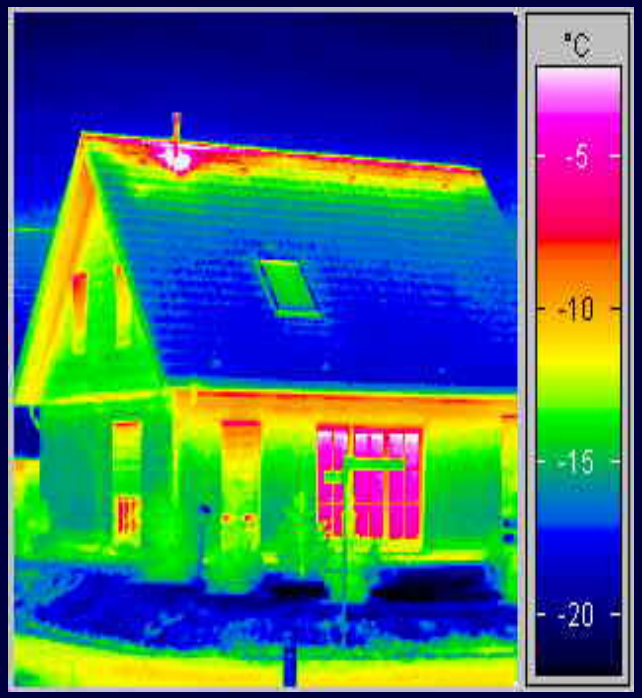

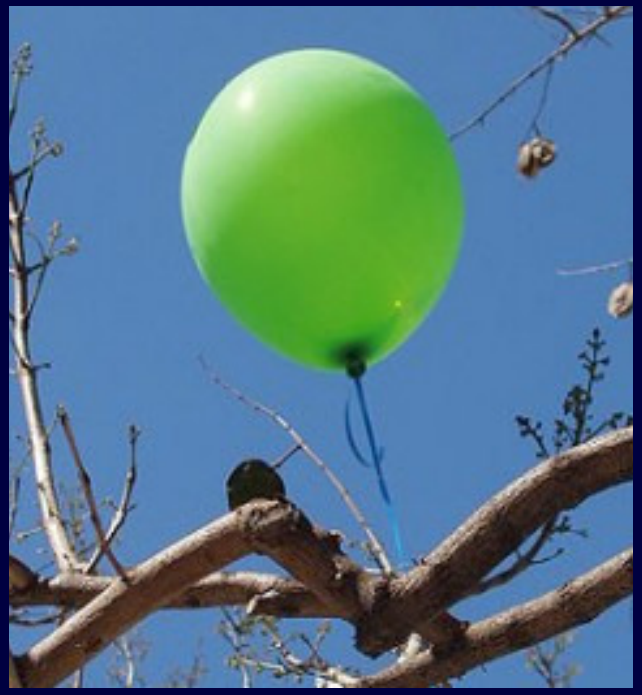

Reading: Elements Ch. 9

Boltzmann Distribution

If we have a system that is coupled to a heat reservoir at temperature T:

- The entropy of the reservoir decreases when the small system extracts energy E_n from it.
- Therefore, this will be less likely (fewer microstates).
- The probability for the small system to be in a particular state with energy E_n is given by the Boltzmann factor:

$$\boxed{P_n = \frac{e^{-E_n / kT}}{Z}}$$

where, $Z = \sum_n e^{-E_n / kT}$ to make $P_{tot} = 1$.

Z is called the "partition function".

$$\boxed{P_n = \frac{d_n e^{-E_n / kT}}{\sum_n d_n e^{-E_n / kT}}}$$

d_n = degeneracy of state n

The Law of Atmospheres

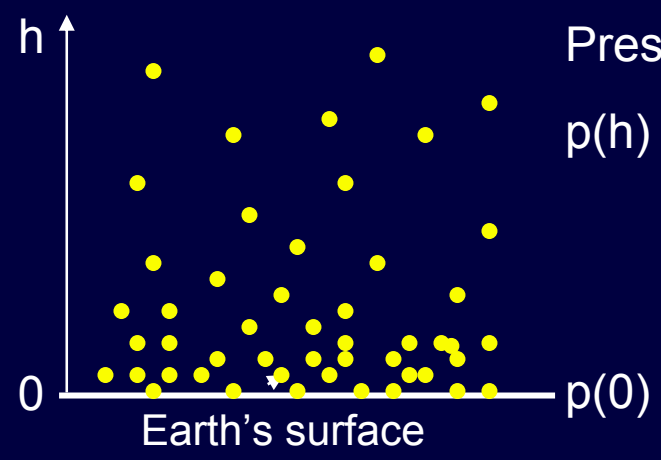

How does atmospheric pressure vary with height?

Pressure:

p(h)

Quick Act: In equilibrium, how would T vary with height?

a) increase b) decrease c) constant

For every state of motion of a molecule at sea level, there's one at height h that's identical except for position. Their energies are the same except for mgh.

Therefore, the ratio of probabilities for those two states is just the Boltzmann factor.

$$\frac{P(h)}{P(0)} = e^{-mgh/kT}$$

The ideal gas law, pV = NkT, tells us that this is also the ratio of pressures.
This is called the "law of atmospheres".

$$\frac{p(h)}{p(0)} = e^{-mgh/kT}$$

Atmosphere (2)

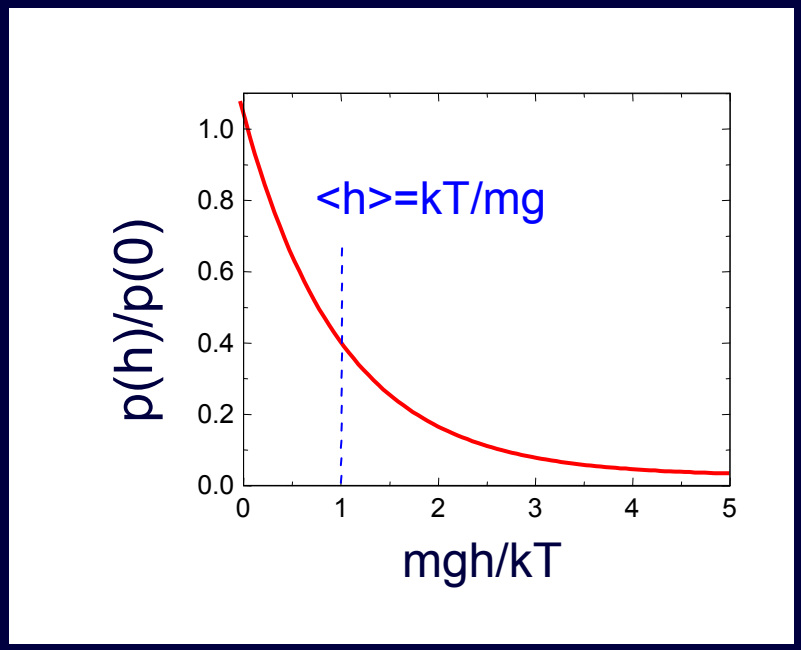

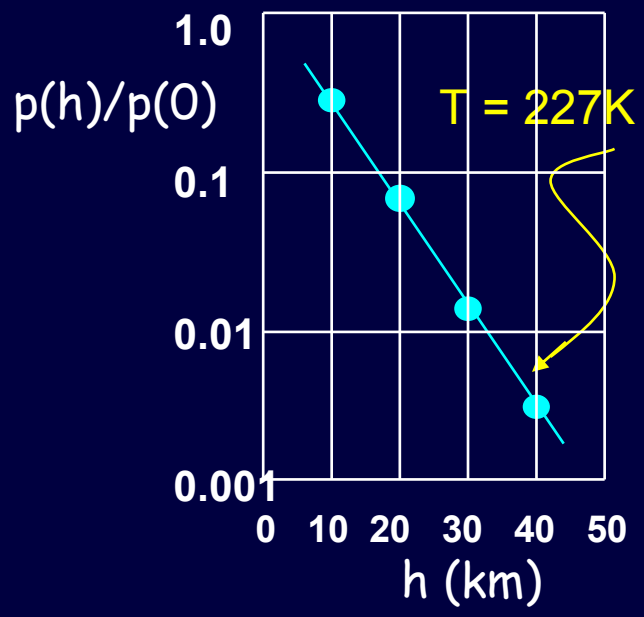

Actual data
(from Kittel, *Thermal Physics*)

Define a characteristic height, h_c:

$$\frac{p(h)}{p(0)} = e^{-mgh/kT} \equiv e^{-h/h_c}$$

where, $h_c = kT/mg$.

Note: m is the mass of one molecule.

From this semi-log plot, $h_c \approx 7$ km is the height at which the atmospheric pressure drops by a factor of e.

Act 1

What is the ratio of atmospheric pressure in Denver (elevation 1 mi = 1609 m) to that at sea level? (Assume the atmosphere is N_2.)

a) 1.00 b) 1.22 c) 0.82

$$m = \frac{\text{molecular weight}}{N_A}$$

$$= \frac{28 \text{ g/mol}}{6.022x10^{23} \text{ molecules/mol}}$$

$$= 4.7x10^{-26} \text{ kg/molecule}$$

$$k = 1.38x10^{-23} \text{ J/K}$$

$$T = 273 \text{ K}$$

Solution

What is the ratio of atmospheric pressure in Denver (elevation 1 mi = 1609 m) to that at sea level? (Assume the atmosphere is N_2.)

a) 1.00 b) 1.22 c) 0.82

$$m = \frac{\textit{molecular weight}}{N_A}$$

$$= \frac{28 \text{ g/mol}}{6.022x10^{23} \text{ molecules/mol}}$$

$$= 4.7x10^{-26} \text{ kg/molecule}$$

$$k = 1.38x10^{-23} \text{ J/K}$$

$$T = 273 \text{ K}$$

$$\frac{p(1\,mile)}{p(sea\ level)} = \exp\left\{-\frac{4.7\times10^{-26}\text{ kg}\cdot 9.8\text{ m/s}^2\cdot 1600\text{ m}}{1.38\times10^{-23}\text{ J/K}\cdot 273\text{ K}}\right\} = 0.822$$

Law of Atmospheres - Discussion

We have now quantitativeliy answered one of the questions that arose earlier in the course:

Which of these will "fly off into the air" and how far?

- O_2 about 7 km
- virus a few cm (if we ignore surface sticking)
- baseball much less than an atomic size

In each case, $h_c = kT/mg$.

Note: h_c is the average height <h> of a collection in thermal equilibrium.

MicroACT:
Explain why the water in a glass won't just spontaneously jump out of the glass as a big blob, but does in fact spontaneously jump out, molecule by molecule.

Law of Atmospheres: Practical Implication – Helium shortage!!

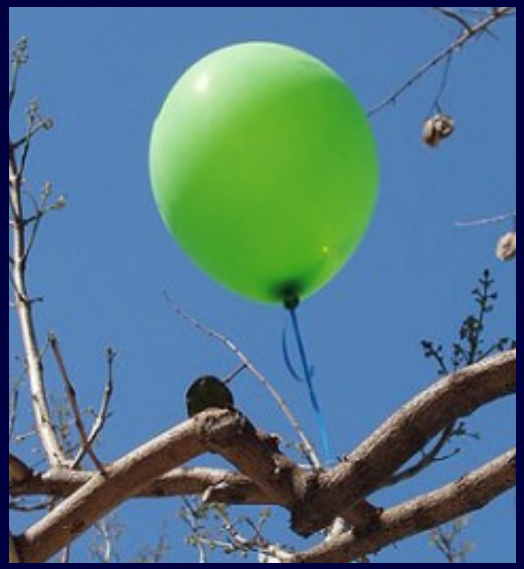

Helium Shortage Has Balloon Sales Dropping - NationalJournal.com

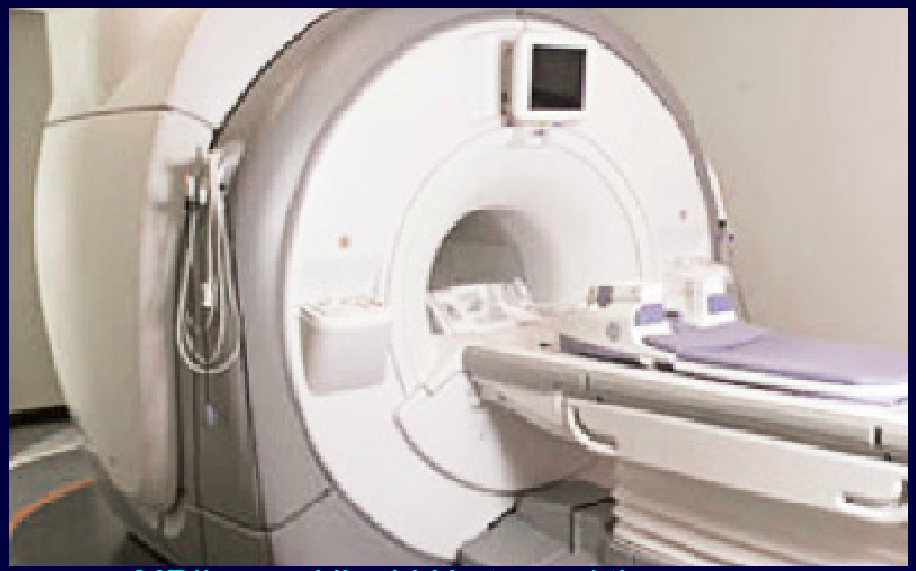

MRI's need liquid He to cool the superconducting magnets…

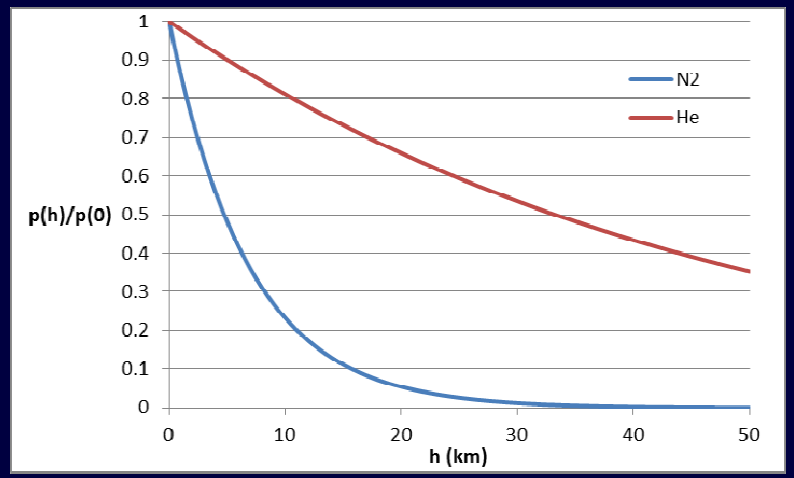

He gas extends much farther up in the atmosphere. Although it's still gravitationally bound to earth, it does get high enough to be ionized by the sun's UV radiation, and then other processes sweep it away…

Exercise: Spin alignment

The magnetic moment of the electron is $\mu_B = 9.28\times10^{-24}$ J/T.

1) At room temperature (300 K), what magnetic field is required to make 2/3 of the electrons have their magnetic moments point along B (that's the low energy state)? Note: This is called the "up" state.

2) What B is needed for 2/3 of the protons ($\mu_p = 1.41\times10^{-26}$ J/T) to be that way?

Solution

The magnetic moment of the electron is $\mu_B = 9.28\times10^{-24}$ J/T.

1) At room temperature (300 K), what magnetic field is required to make 2/3 of the electrons have their magnetic moments point along B (that's the low energy state)? Note: This is called the "up" state.

If you take ratios of probabilities, the normalization factor cancels.

$$P_{up} / P_{down} = 2 = e^{-(E_{up}-E_{down})/kT} = e^{2\mu_B B/kT}$$

$$\ln 2 = 2\mu_B B / kT$$

$$B = kT \ln 2 / 2\mu_B = 150 \text{ T}$$

Typical MRI field ~ 2 T.

2) What B is needed for 2/3 of the protons ($\mu_p = 1.41\times10^{-26}$ J/T) to be that way?

μ_p is smaller than μ_B by a factor of 658, so B must be larger by that factor:

$B = 9.9\times10^4$ T.

We can make 150 T fields (not easily), but not 10^5 T.
That's as large as the field of some neutron stars.

Blackbody Radiation

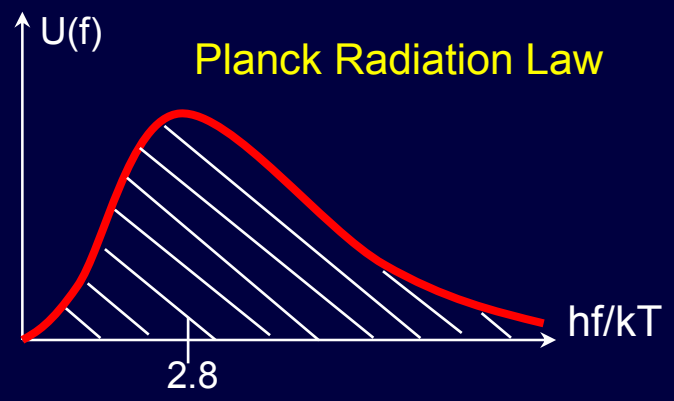

The Planck law gives the spectrum of electromagnetic energy contained in modes with frequencies between f and f + Δf:

$$U(f) \propto \frac{f^3}{e^{hf/kT} - 1}$$

$$U(\lambda) \propto \frac{1}{\lambda^5} \frac{1}{e^{hc/\lambda kT} - 1}$$

The peak wavelength:

$$\lambda_{max} T = 0.0029 \text{ m-K}$$

This relation is known as Wien's Displacement law.

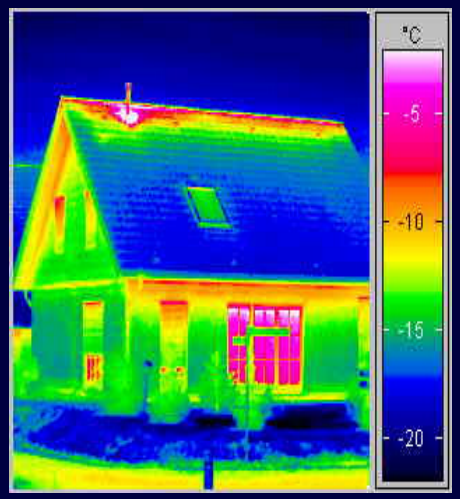

Heat loss through windows

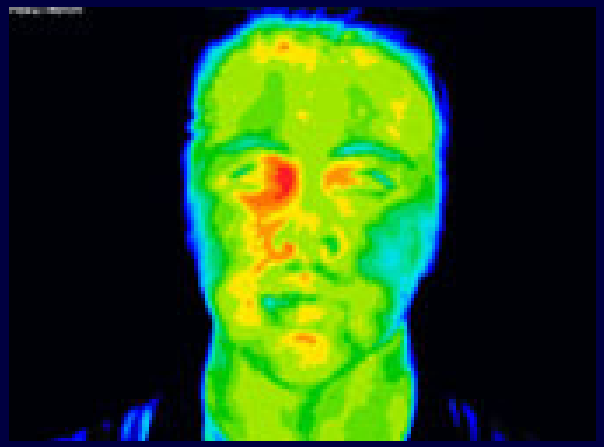

Infection of right eye and sinus

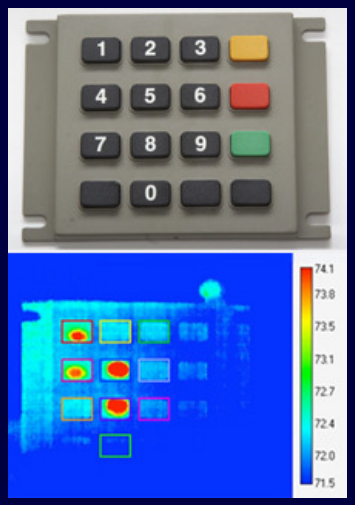

The code was 1485

FYI:
What is the biggest black body?
The entire Universe!

The universe started with a big bang – an incredibly rapid expansion involving immense densities of very hot plasma. After about 400,000 years, the plasma cooled and became transparent (ionized hydrogen becomes neutral when T ~ 3000 K). We can see the thermal radiation that was present at that time.

The universe has expanded and cooled since then, so what we see a lower T.

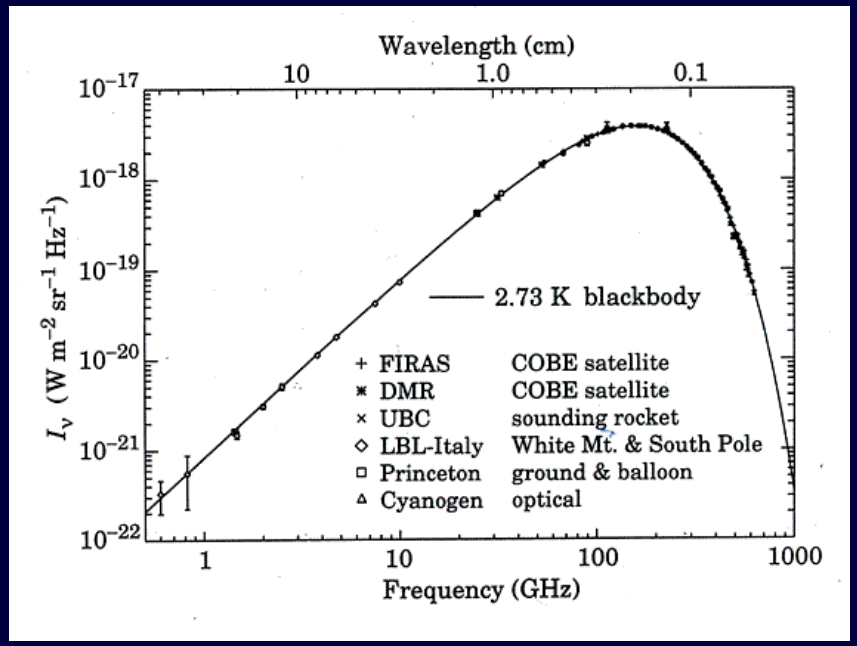

In 1965 Bell Labs researchers Penzias and Wilson found some unexplained *microwave noise* on their RF antenna. This noise turned out to be the cooled remnants of the black-body radiation. It has T = 2.73 K (f_{max} ~ 160 GHz).

The Cosmic Microwave Background has the best black-body spectrum ever observed.

Act 2

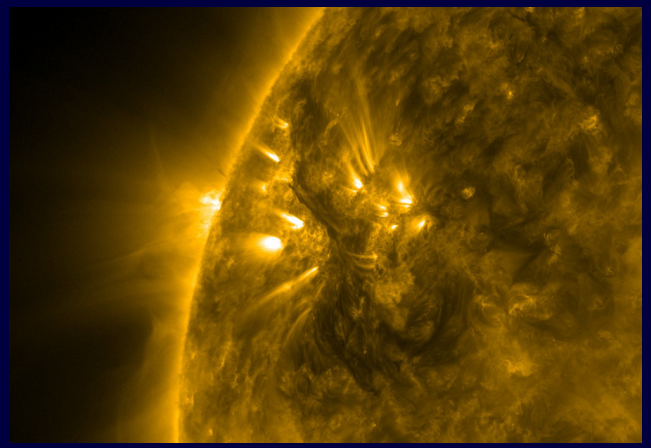

The surface temperature of the sun is T ~ 6000 K. What is the wavelength of the peak emission?

a) 970 nm (near infrared)
b) 510 nm (green)
c) 485 nm (blue)

http://apod.nasa.gov/apod/ap100522.html

Solution

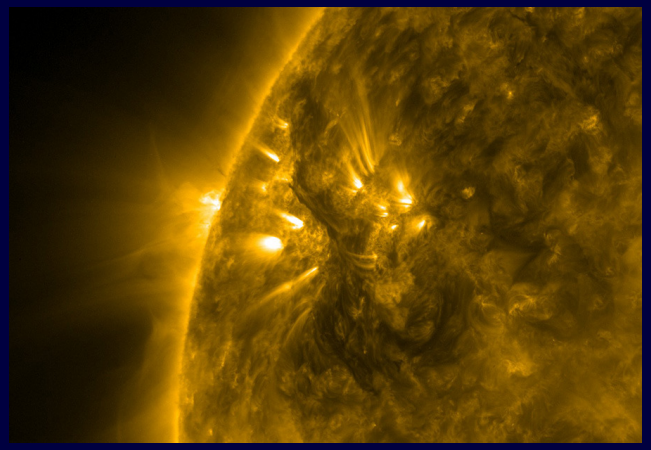

The surface temperature of the sun is T ~ 6000 K. What is the wavelength of the peak emission?

a) 970 nm (near infrared)
b) 510 nm (green)
c) 485 nm (blue)

http://apod.nasa.gov/apod/ap100522.html

$$\lambda_{max} = 0.0029 \text{ m-K} / 6000 \text{ K}$$
$$= 4.83 \times 10^{-7} \text{ m}$$
$$= 483 \text{ nm}$$

Note: If you can measure the spectrum, you can infer the temperature of distant stars.

What is the Total Energy Radiated?

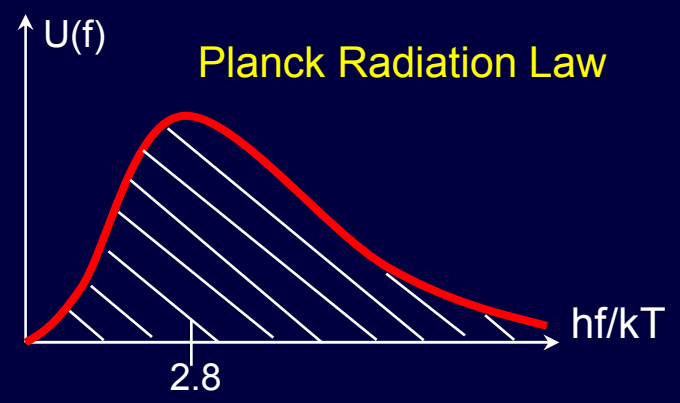

The Planck law gives the spectrum of electromagnetic energy contained in modes with frequencies between f and f + Δf:

$$U(f) \propto \frac{f^3}{e^{hf/kT} - 1}$$

Integrating over all frequencies gives the total radiated energy per unit surface area:

$$\int_0^\infty U(f)\,df \propto \int_0^\infty \frac{f^3}{e^{hf/kT} - 1}\,df = \left(\frac{kT}{h}\right)^4 \boxed{\int_0^\infty \frac{x^3}{e^x - 1}\,dx} \qquad x = hf/kT$$

Just a number: $\pi^4/15$

The power radiated per unit surface area by a perfect radiator is:

$$\boxed{J = \sigma_{SB} T^4}$$

Stefan-Boltzmann Law of Radiation

σ_{SB} = 5.670×10^{-8} W m^{-2} K^{-4} Stefan-Boltzmann constant

The total power radiated = J×Area

Exercise: Thermal Radiation

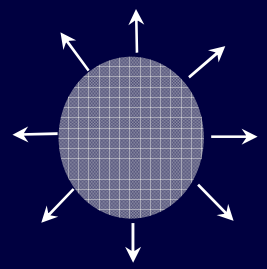

Calculate the power radiated by a 10-cm-diameter sphere of aluminum at room temperature (20° C). (Assume it is a perfect radiator.)

Solution

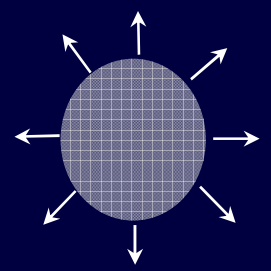

Calculate the power radiated by a 10-cm-diameter sphere of aluminum at room temperature (20° C). (Assume it is a perfect radiator.)

$$J = \sigma_{SB} T^4 = (5.670 \times 10^{-8}\ \text{W m}^{-2}\ \text{K}^{-4})(293\ \text{K})^4$$

$$= 418\ \text{W/m}^2 \quad \text{(power radiated per area)}$$

$$A = 4\pi r^2 = 4\pi(5 \times 10^{-2}\ \text{m})^2 = 3.14 \times 10^{-2}\ \text{m}^2$$

$$\text{Power} = J \times A = (418\ \text{W/m}^2)(3.14 \times 10^{-2}\ \text{m}^2) = 13\ \text{Watts}$$

Home exercise: Calculate how much power your body (at T = 310 K) is radiating. If you ignore the inward flux at T = 293 K from the room, the answer is roughly 1000 W! (For comparison, a hair dryer is about 2000 W.) However, if you subtract off the input flux, you get a net of about 200 W radiated power.

Not all Bodies are Black

Real materials are not truly "black" (*i.e.*, they don't completely absorb all wavelengths). The fraction absorbed is called absorbance, which is equal* to its emissivity, *e*, a dimensionless number $0 \leq e \leq 1$ that depends on the properties of the surface.

e = 1 for an ideal emitter (an ideal blackbody absorber).

e = 0 for something that doesn't emit (or absorb) at all, i.e., a perfect reflector.

Modified Stefan-Boltzmann Law of Radiation:

$$J = \mathrm{e}\,\sigma_{SB} T^4$$

Typical emissivities (300 K):

gold, polished	0.02
aluminum, anodized	0.55
white paper	0.68
brick	0.93
soot	0.95
skin (!)	0.98

*If this equality didn't hold, we wouldn't have thermal equilibrium.

Application:
The Earth's Temperature

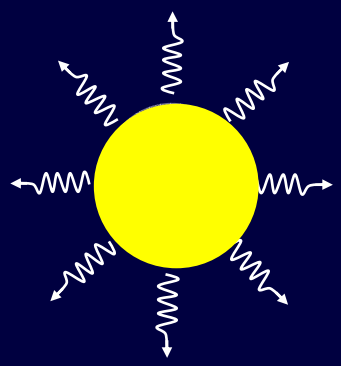

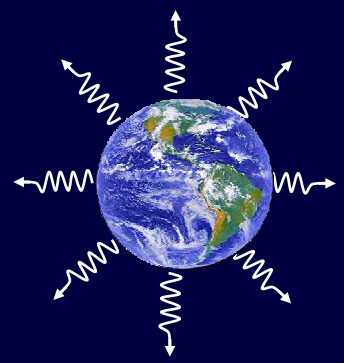

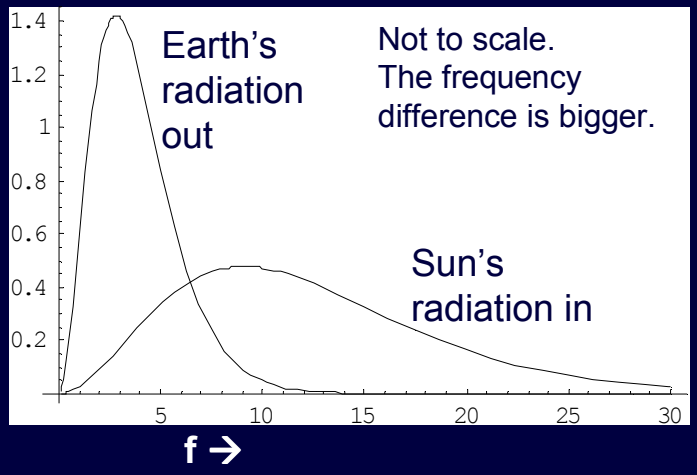

The Earth's temperature remains approximately constant, because the thermal radiation it receives from the Sun is balanced by the thermal radiation it emits.

This works because, although the Sun is much hotter (and therefore emits much more energy), the Earth only receives a small fraction.

The Earth's Temperature (2)

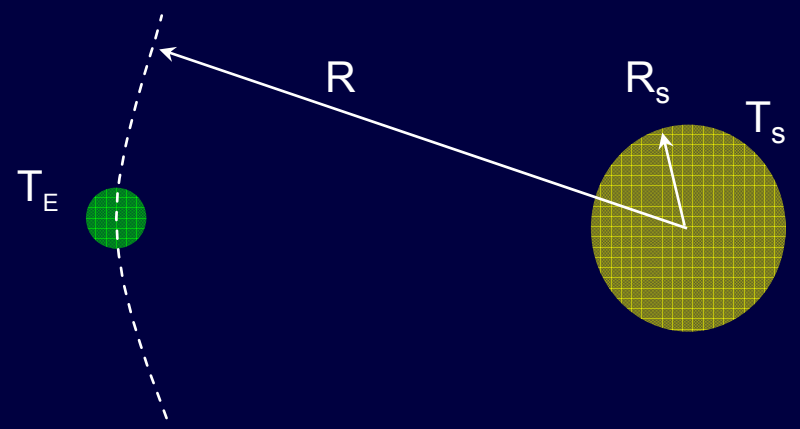

J_S = Sun's flux at its surface = $\sigma_{SB} T_S^4$

J_R = Sun's flux at the Earth = $\sigma_{SB} T_S^4 (R_S/R)^2$

J_E = Earth's flux at its surface = $\sigma_{SB} T_E^4$

$R_S = 7\times10^8$ m

$R = 1.5\times10^{11}$ m

$T_S = 5800$ K

Balance the energy flow:

Power absorbed from sun = Power radiated by earth

$$J_R\left(\pi R_E^2\right) = J_E\left(4\pi R_E^2\right)$$

$$J_R = 4J_E$$

$$\sigma_{SB} T_S^4 \left(\frac{R_S}{R}\right)^2 = 4\sigma_{SB} T_E^4$$

$$T_E = \left(\frac{R_S}{2R}\right)^{1/2} T_S$$

$$= 280 \text{ K}$$

~ room temperature!

The Earth's Temperature (3)

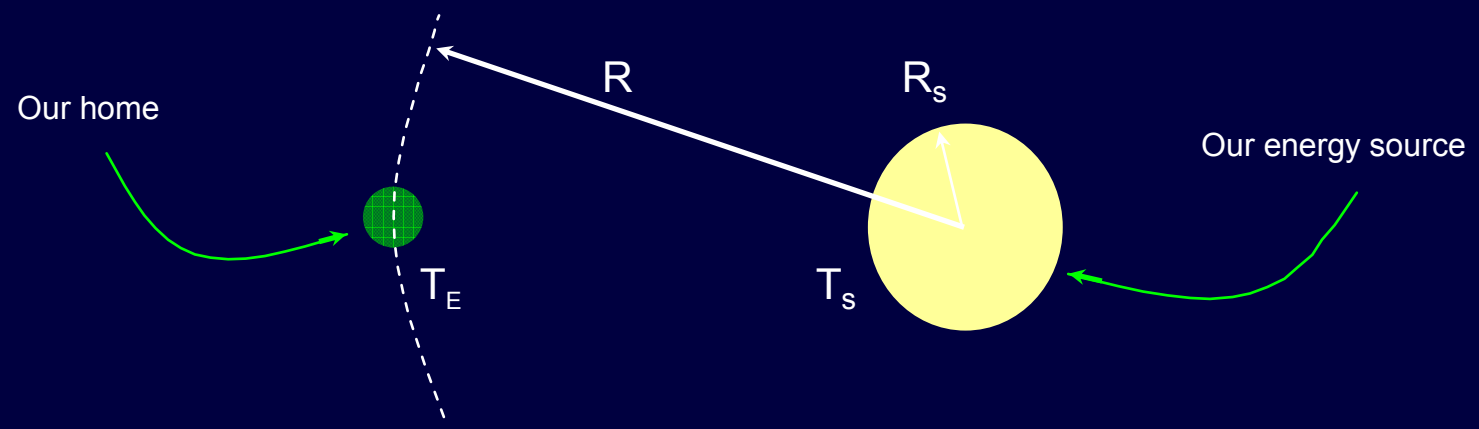

Previously, we did not account for the fact that about 30% of the sun's radiation reflects off our atmosphere! (The planet's "albedo".)

30% less input from the sun means about 8% lower temperature because $T \propto P^{1/4}$. This factor reduces our best estimate of the Earth's temperature by about 30 K. Now T_E = 250 K, or 0° F. Brrr!

In fact the average surface temperature of the Earth is about 290 K, or about 60° F, just right for Earthly life. (coincidence? I think not.)

The extra 60° F of warming is mainly due to the "greenhouse effect", the fact that some of the radiation from the Earth is reflected back by the atmosphere. What exactly is the "greenhouse effect"?

Remember Molecular vibrations:

Polyatomic molecules (e.g., CO_2, H_2O, CH_4) have rotational and vibrational modes that correspond to photon wavelengths (energies) in the infrared. These molecules absorb (and emit) IR radiation much more effectively than O_2 and N_2.

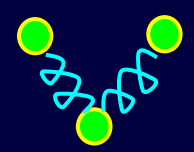

CO_2 or H_2O

Strong absorption in the infrared.
(rotational and vibrational motions)

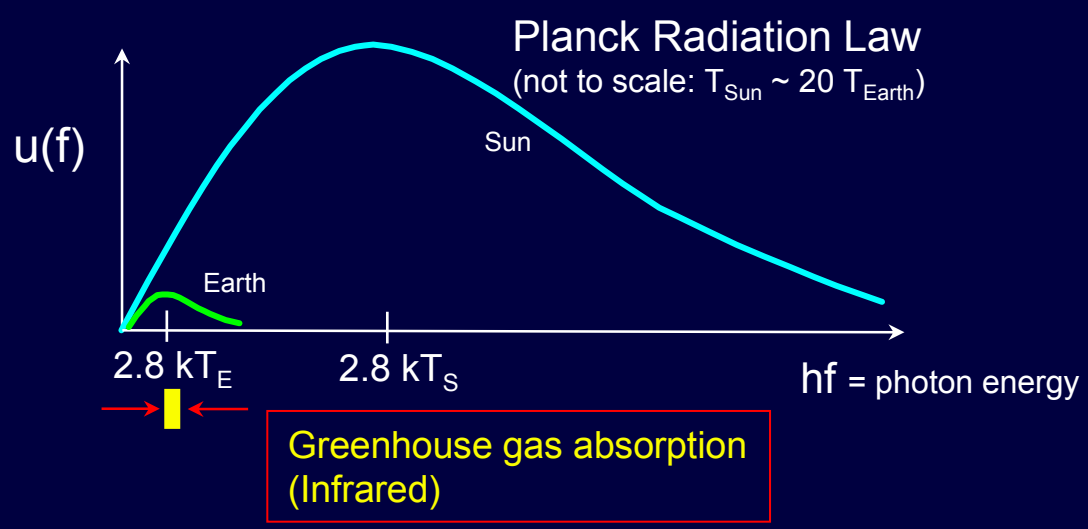

This absorption is in the middle of the Earth's thermal spectrum, but in the tail of the Sun's.

The result is that our atmosphere lets most of the sunlight through, but absorbs a larger fraction of the radiation that the Earth emits.

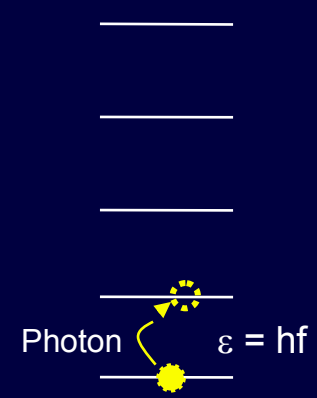

Some Absorption Spectra

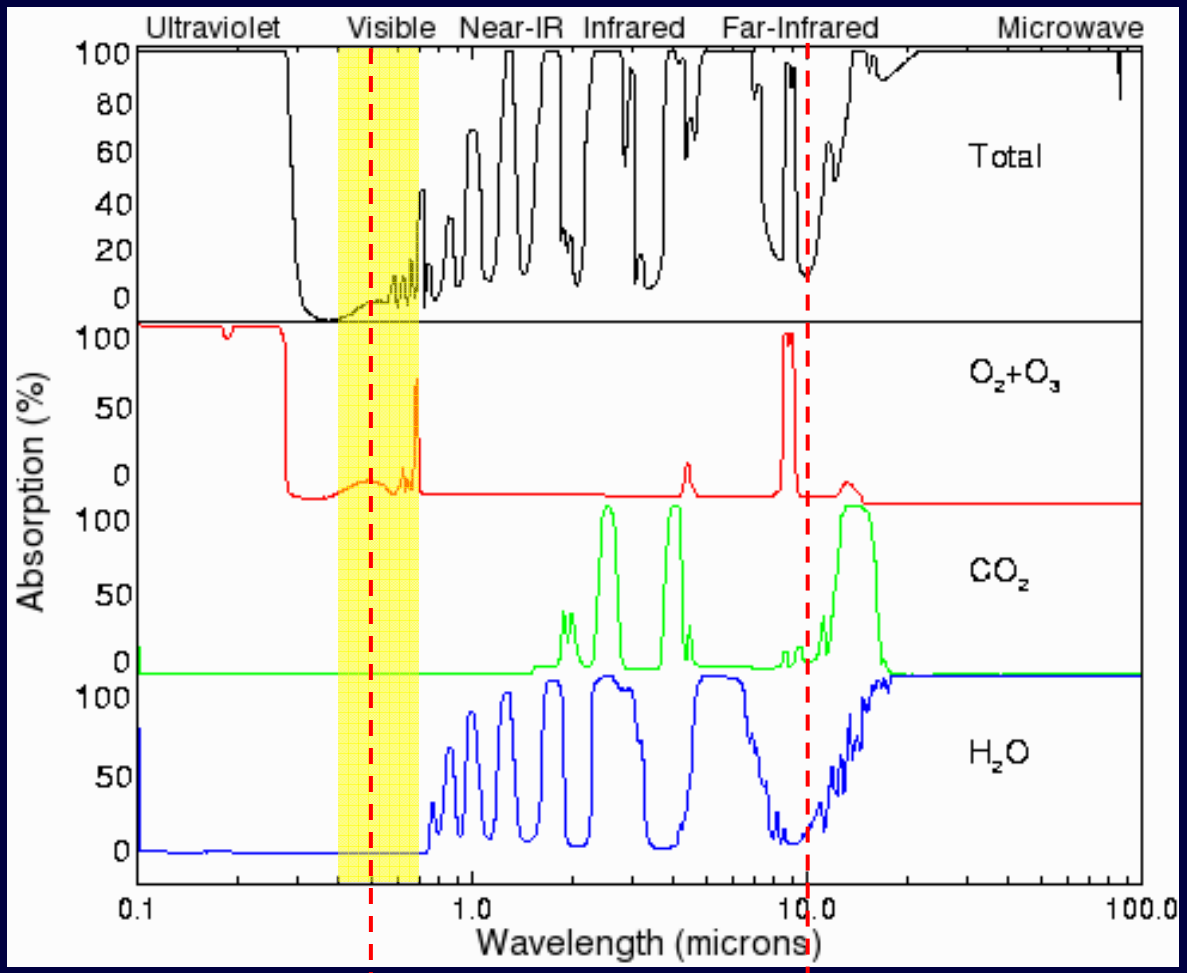

Water is the most important greenhouse gas.

Peak wavelength of Sun's thermal spectrum

Peak wavelength of Earth's thermal spectrum

The Greenhouse Effect

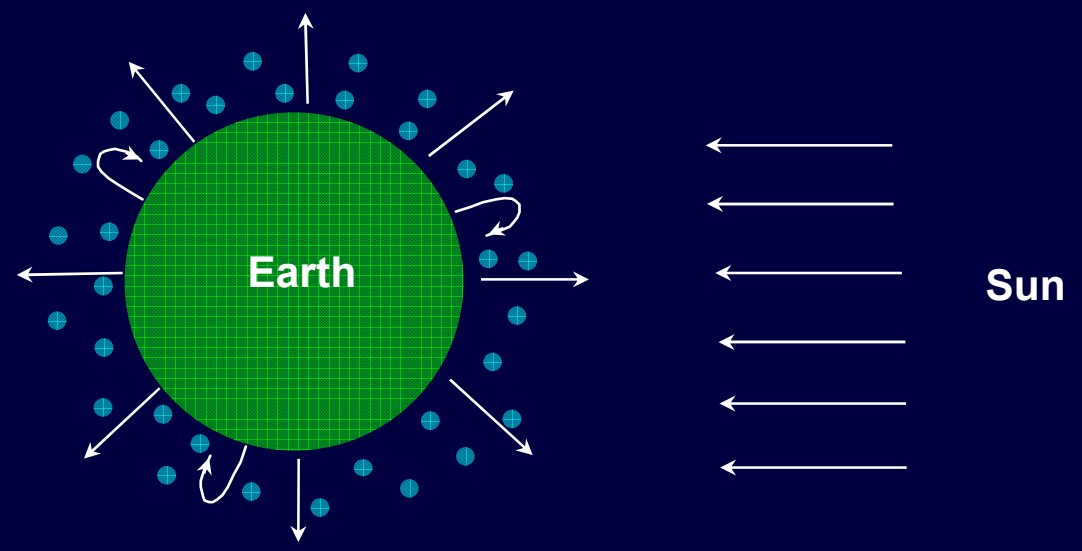

Thermal radiation from the earth (infrared) is absorbed by certain gases in our atmosphere (such as CO_2) and redirected back to earth.

These 'greenhouse gases' provide additional warming to our planet - essential for life as we know it.

Radiation from the sun is not affected much by the greenhouse gases because it has a much different frequency spectrum.

Mars has a thin atmosphere with few greenhouse gases: 70° F in the day and -130° F at night. Venus has lots of CO_2 : T = 800° F